Date: _____ Identify properties of 3-D shapes

Shape	Name	Vertices	Edges	Faces
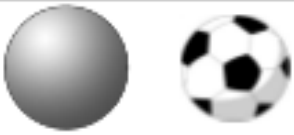				
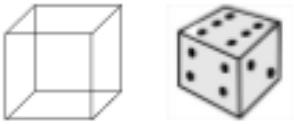				
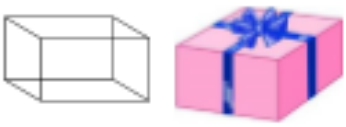				
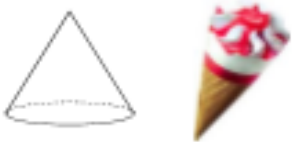				
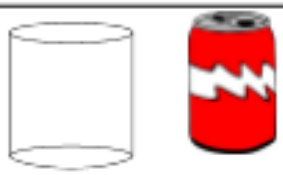				
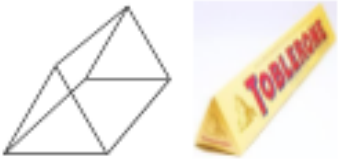				
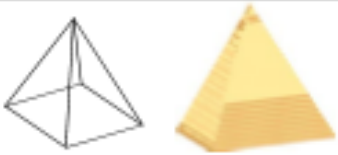				
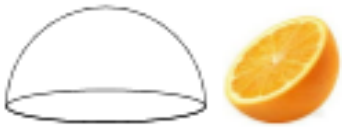				

The view you have of each of these 3-D shapes means that you can only see one of each of their faces.

For each question make a list of the 3-D shapes that it could be

Sphere	Cube	Cuboid	Cone	Cylinder
Hemisphere	_____ - based pyramid		_____ prism	

1) 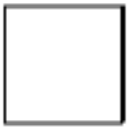

2) 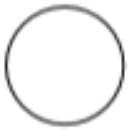

3) 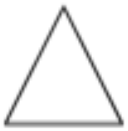

4) 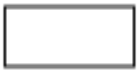

5) 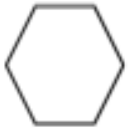

6) 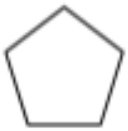

7) 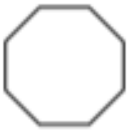

8) 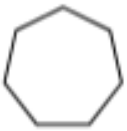