# Chilli Challenge

## Y1 Fractions Maths Cards

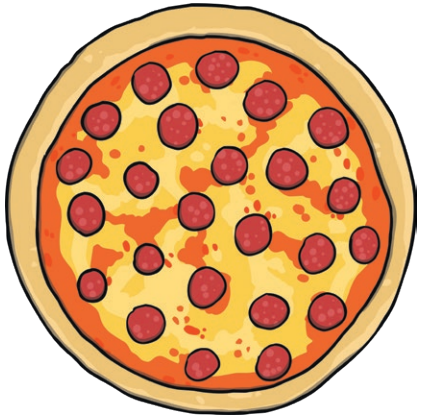

Chilli Challenge: Nice and Spicy!

### Recognise Fractions

Recognise, find and name a half as one of two equal parts of an object or shape.

Draw a line to split this object into 2 equal halves.

twinkl.com

Chilli Challenge: Nice and Spicy!

### Recognise Fractions

Recognise, find and name a half as one of two equal parts of an object or shape.

Draw a line to split this shape into 2 equal halves.

twinkl.com

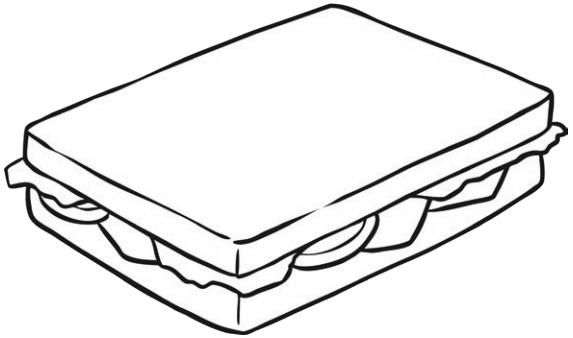

Chilli Challenge: Nice and Spicy!

### Recognise Fractions

Recognise, find and name a quarter as one of four equal parts of an object or shape.

Draw 2 lines to split this object into 4 equal quarters

twinkl.com

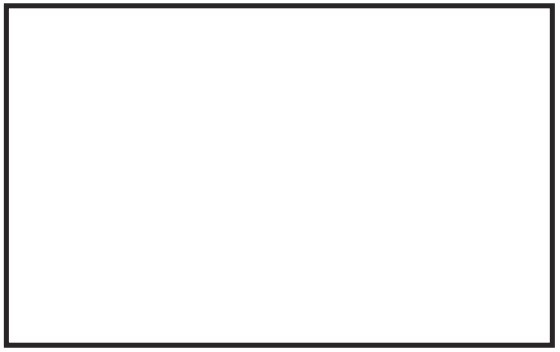

Chilli Challenge: Nice and Spicy!

## Recognise Fractions

Recognise, find and name a quarter as one of four equal parts of an object or shape.

Draw 2 lines to split this object into 4 equal quarters

twinkl.com

# Chilli Challenge

## Y1 Fractions Maths Cards Answers

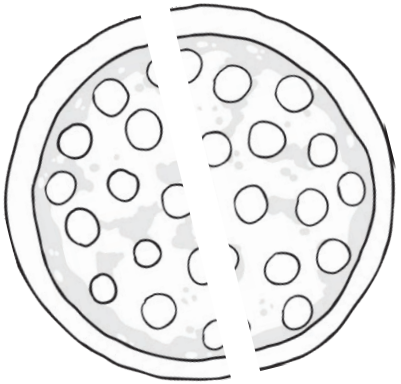

Chilli Challenge: Nice and Spicy!

**Recognise Fractions**

Recognise, find and name a half as one of two equal parts of an object or shape.

Draw a line to split this object into 2 equal halves.

twinkl.com

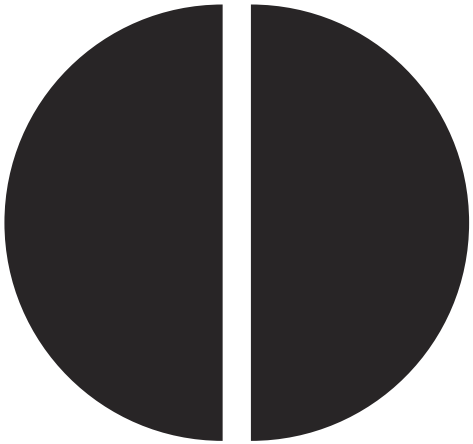

Chilli Challenge: Nice and Spicy!

**Recognise Fractions**

Recognise, find and name a half as one of two equal parts of an object or shape.

Draw a line to split this shape into 2 equal halves.

twinkl.com

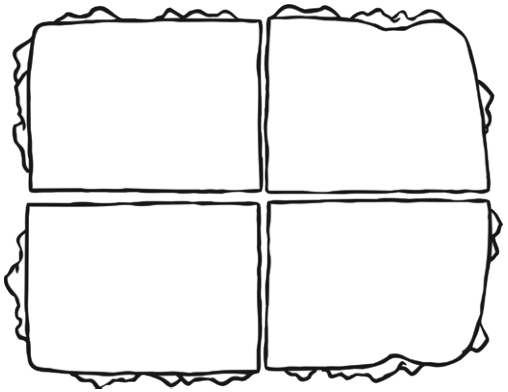

Chilli Challenge: Nice and Spicy!

**Recognise Fractions**

Recognise, find and name a quarter as one of four equal parts of an object or shape.

Draw 2 lines to split this object into 4 equal quarters

twinkl.com

Chilli Challenge: Nice and Spicy!

## Recognise Fractions

Recognise, find and name a quarter as one of four equal parts of an object or shape.

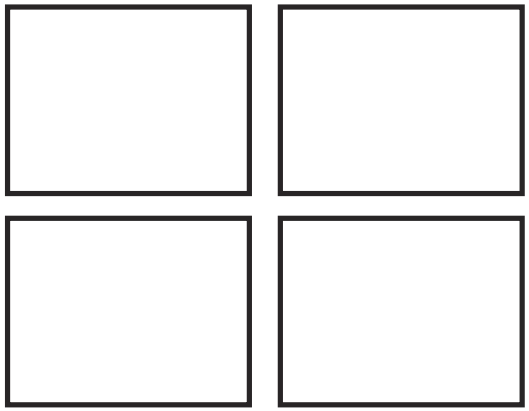

Draw 2 lines to split this object into 4 equal quarters

twinkl.com

# Chilli Challenge

## Y1 Fractions Maths Cards

Chilli Challenge: It's getting hot!

### Recognise Fractions

Recognise, find and name a half as one of two equal parts of an object, shape, or quantity.

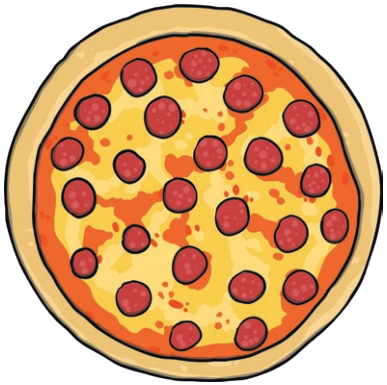

Draw a line to split this object into 2 equal halves.

twinkl.com

Chilli Challenge: It's getting hot!

### Recognise Fractions

Recognise, find and name a half as one of two equal parts of an object, shape, or quantity.

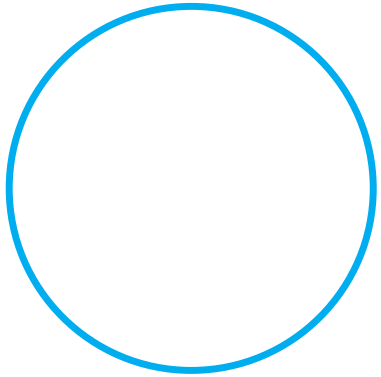

Draw a line to split this object into 2 equal halves.

twinkl.com

Chilli Challenge: It's getting hot!

### Recognise Fractions

Recognise, find and name a half as one of two equal parts of an object, shape, or quantity.

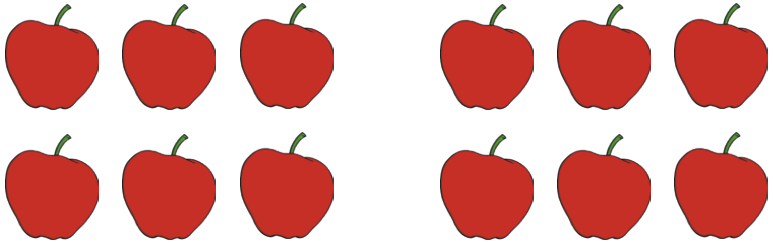

Circle half of these.

twinkl.com

Chilli Challenge: It's getting hot!

## Recognise Fractions

Recognise, find and name a half as one of two equal parts of an object, shape, or quantity.

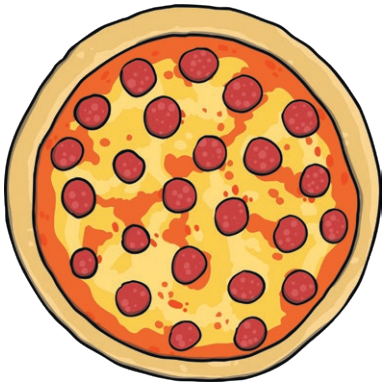

Draw 2 lines to split this object into 4 equal quarters

twinkl.com

Chilli Challenge: It's getting hot!

## Recognise Fractions

Recognise, find and name a half as one of two equal parts of an object, shape, or quantity.

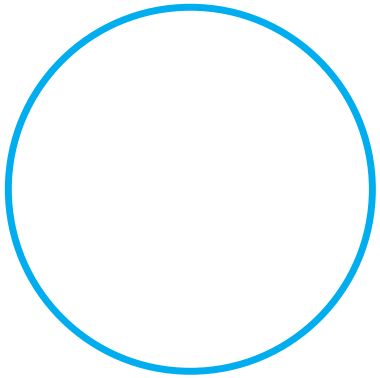

Draw 2 lines to split this object into 4 equal quarters

twinkl.com

Chilli Challenge: It's getting hot!

## Recognise Fractions

Recognise, find and name a half as one of two equal parts of an object, shape, or quantity.

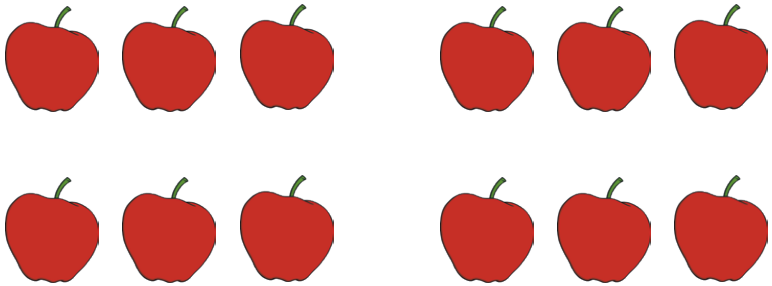

Circle a quarter of these.

twinkl.com

# Chilli Challenge

## Y1 Fractions Maths Cards Answers

Chilli Challenge: It's getting hot!

**Recognise Fractions**

Recognise, find and name a half as one of two equal parts of an object, shape, or quantity.

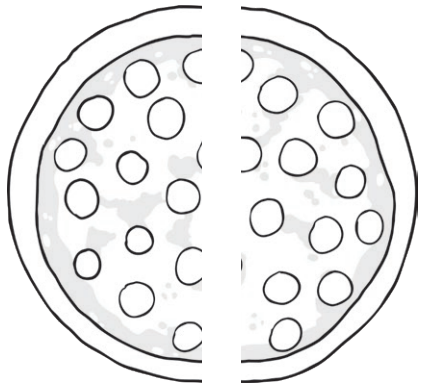

Draw a line to split this object into 2 equal halves.

twinkl.com

Chilli Challenge: It's getting hot!

**Recognise Fractions**

Recognise, find and name a half as one of two equal parts of an object, shape, or quantity.

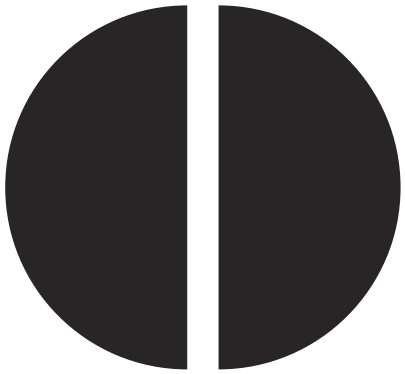

Draw a line to split this object into 2 equal halves.

twinkl.com

Chilli Challenge: It's getting hot!

**Recognise Fractions**

Recognise, find and name a half as one of two equal parts of an object, shape, or quantity.

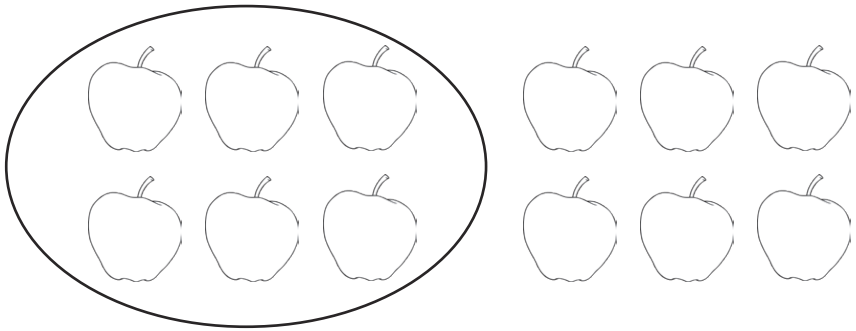

Circle half of these.

twinkl.com

Chilli Challenge: It's getting hot!

## Recognise Fractions

Recognise, find and name a half as one of two equal parts of an object, shape, or quantity.

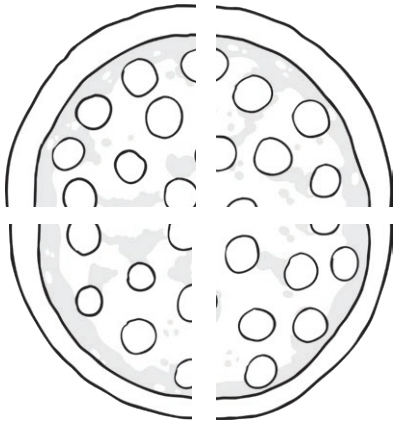

Draw 2 lines to split this object into 4 equal quarters

twinkl.com

Chilli Challenge: It's getting hot!

## Recognise Fractions

Recognise, find and name a half as one of two equal parts of an object, shape, or quantity.

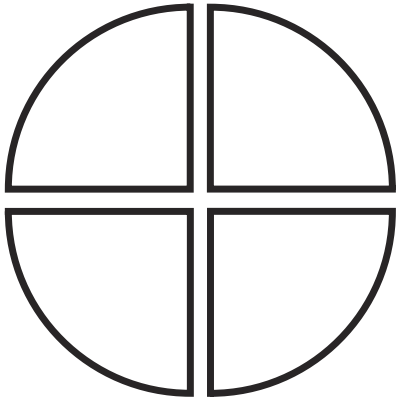

Draw 2 lines to split this object into 4 equal quarters

twinkl.com

Chilli Challenge: It's getting hot!

## Recognise Fractions

Recognise, find and name a half as one of two equal parts of an object, shape, or quantity.

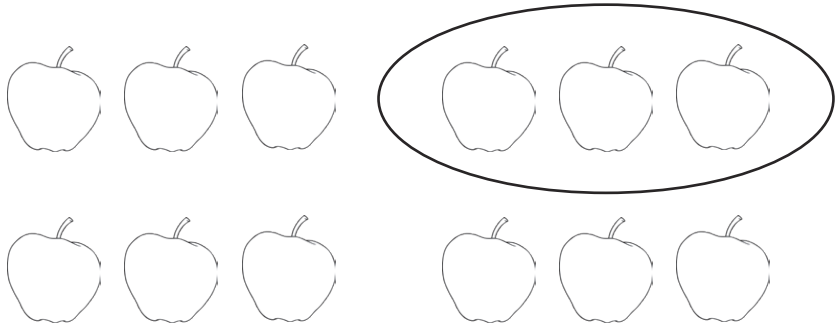

Circle a quarter of these.

twinkl.com

# Chilli Challenge

## Y1 Fractions Maths Cards

Chilli Challenge: Burning up

**Recognise Fractions**

Recognise, find and name a half as one of two equal parts of an object, shape, or quantity in various contexts, using reasoning.

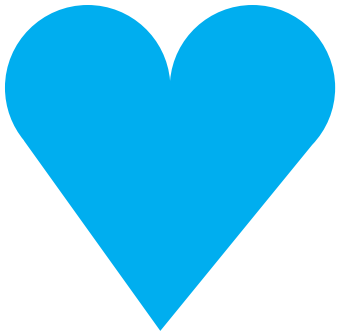

Explain how this object can be divided into halves.

twinkl.com

Chilli Challenge: Burning up

**Recognise Fractions**

Recognise, find and name a half as one of two equal parts of an object, shape, or quantity in various contexts, using reasoning.

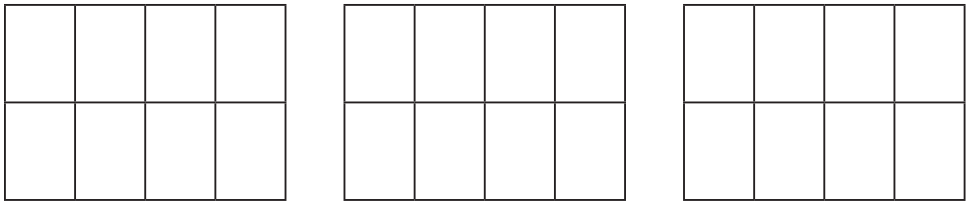

Explain how you would shade these two shapes in different ways to show half.

twinkl.com

Chilli Challenge: Burning up

**Recognise Fractions**

Recognise, find and name a half as one of two equal parts of an object, shape, or quantity in various contexts, using reasoning.

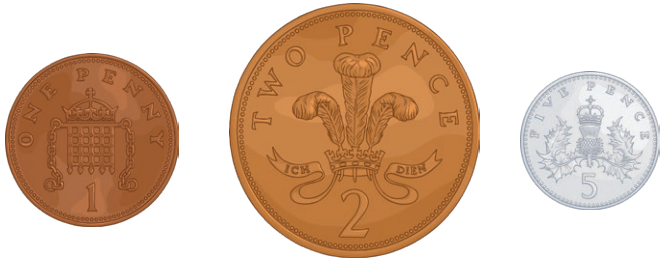

What coins can make half of this amount?

twinkl.com

Chilli Challenge: Burning Up!

## Recognise Fractions

Recognise, find and name a half as one of two equal parts of an object, shape, or quantity in various contexts, using reasoning.

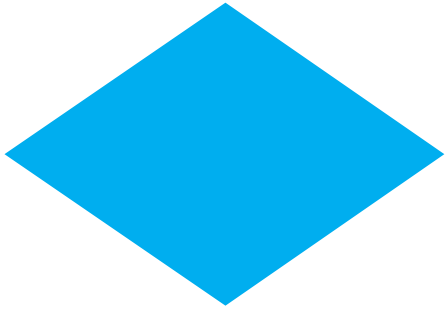

Explain how this object can be divided into quarters.

twinkl.com

Chilli Challenge: Burning Up!

## Recognise Fractions

Recognise, find and name a half as one of two equal parts of an object, shape, or quantity in various contexts, using reasoning.

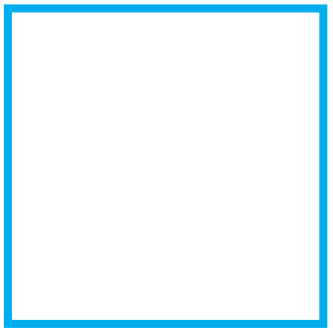

Explain how you would shade a quarter of this square.

twinkl.com

Chilli Challenge: Burning Up!

## Recognise Fractions

Recognise, find and name a half as one of two equal parts of an object, shape, or quantity in various contexts, using reasoning.

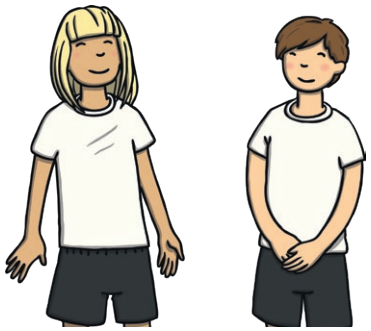

A quarter of the children in a class are boys. How many girls could there be in the class?

twinkl.com

# Chilli Challenge

## Y1 Fractions Maths Cards

## Answers

Chilli Challenge: Burning up

**Recognise Fractions**

Recognise, find and name a half as one of two equal parts of an object, shape, or quantity in various contexts, using reasoning.

Explain how this object can be divided into halves.

**Drawing a straight line through the middle from top to bottom (NOT across from left to right).**

twinkl.com

Chilli Challenge: Burning up

**Recognise Fractions**

Recognise, find and name a half as one of two equal parts of an object, shape, or quantity in various contexts, using reasoning.

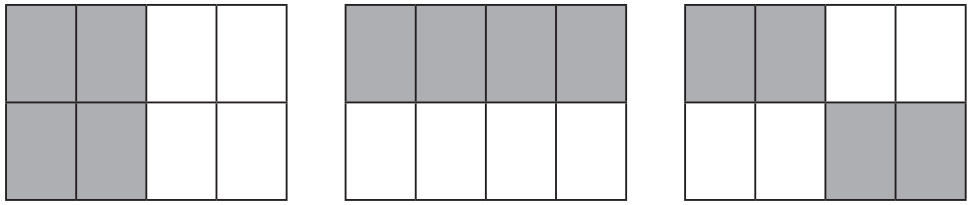

Explain how you would shade these two shapes in different ways to show half.

twinkl.com

Chilli Challenge: Burning up

**Recognise Fractions**

Recognise, find and name a half as one of two equal parts of an object, shape, or quantity in various contexts, using reasoning.

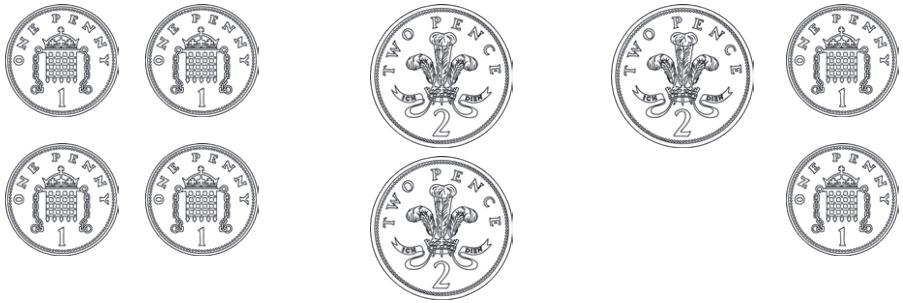

What coins can make half of this amount?

twinkl.com

Chilli Challenge: Burning Up!

## Recognise Fractions

Recognise, find and name a half as one of two equal parts of an object, shape, or quantity in various contexts, using reasoning.

Explain how this object can be divided into quarters.

**Either of:**

- **Drawing a line across from left to right and another line from top to bottom.**
- **Drawing two diagonal lines going across the shape from top left to bottom right and top right to bottom left.**

twinkl.com

Chilli Challenge: Burning Up!

## Recognise Fractions

Recognise, find and name a half as one of two equal parts of an object, shape, or quantity in various contexts, using reasoning.

Explain how you would shade a quarter of this square.

**Either of:**

- **Drawing a line across from left to right and another line from top to bottom.**
- **Drawing two diagonal lines going across the shape from top left to bottom right and top right to bottom left.**

twinkl.com

Chilli Challenge: Burning Up!

## Recognise Fractions

Recognise, find and name a half as one of two equal parts of an object, shape, or quantity in various contexts, using reasoning.

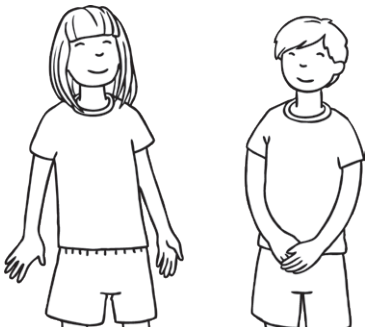

A quarter of the children in a class are boys. How many girls could there be in the class?

**three quarters**

twinkl.com