Your Task

Using the images below, please support your child to write down the time each clock is showing.

There are 30 minutes in half of an hour.

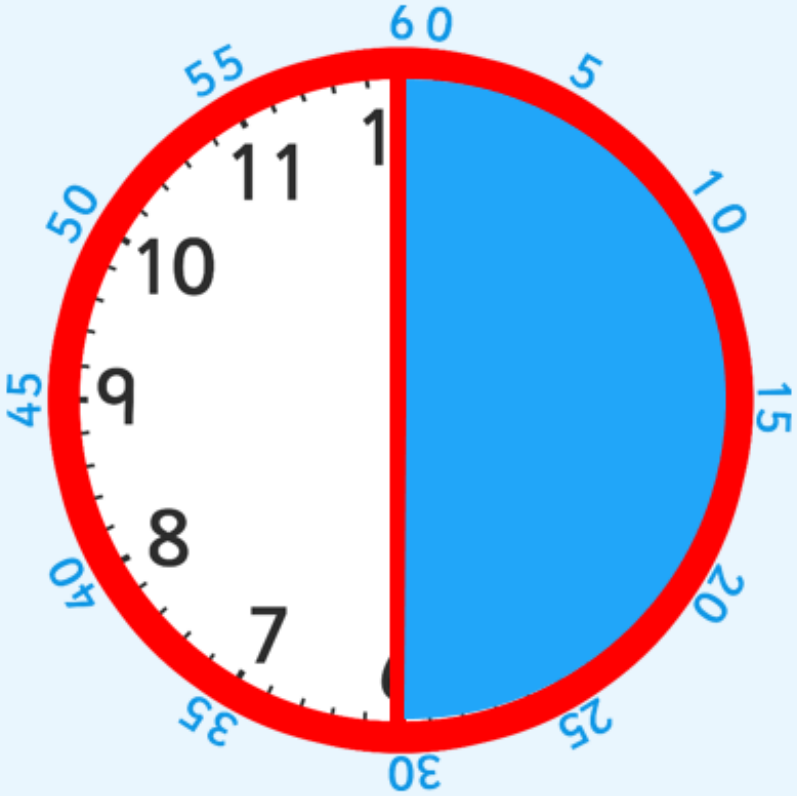

When it is 30 minutes past the hour we say '**half past**' the hour.

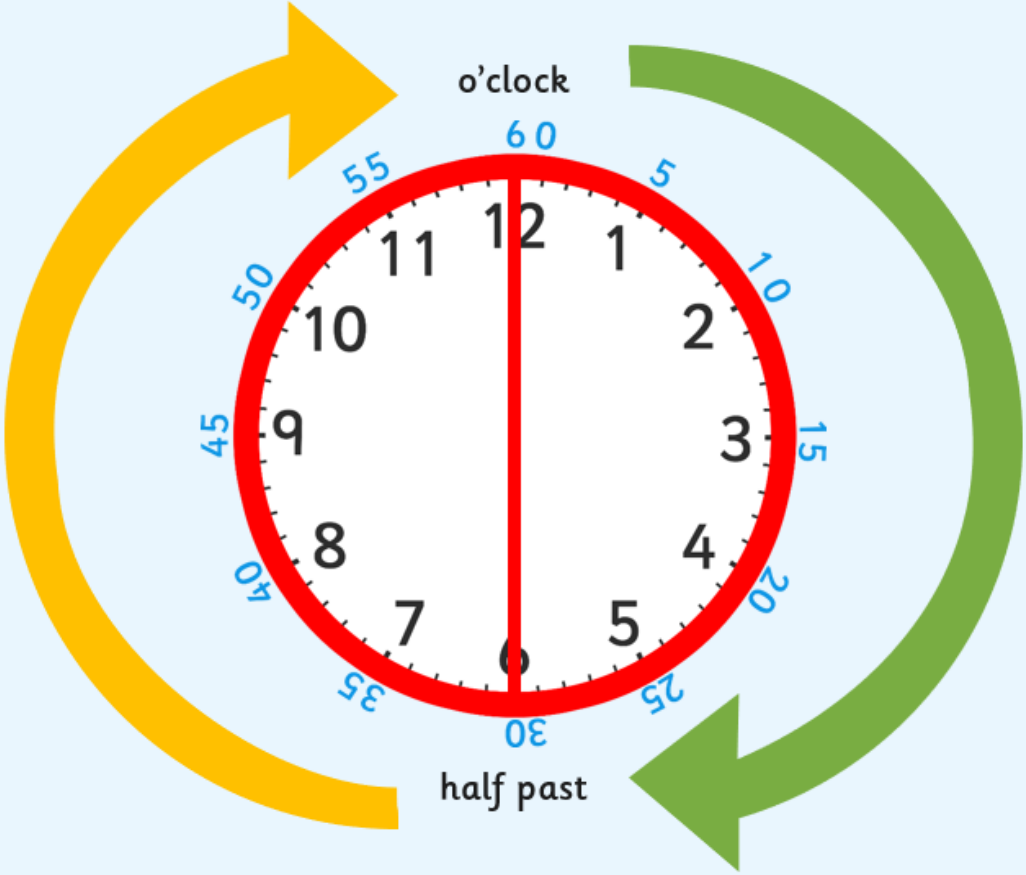

When the big hand points to 3, it means...

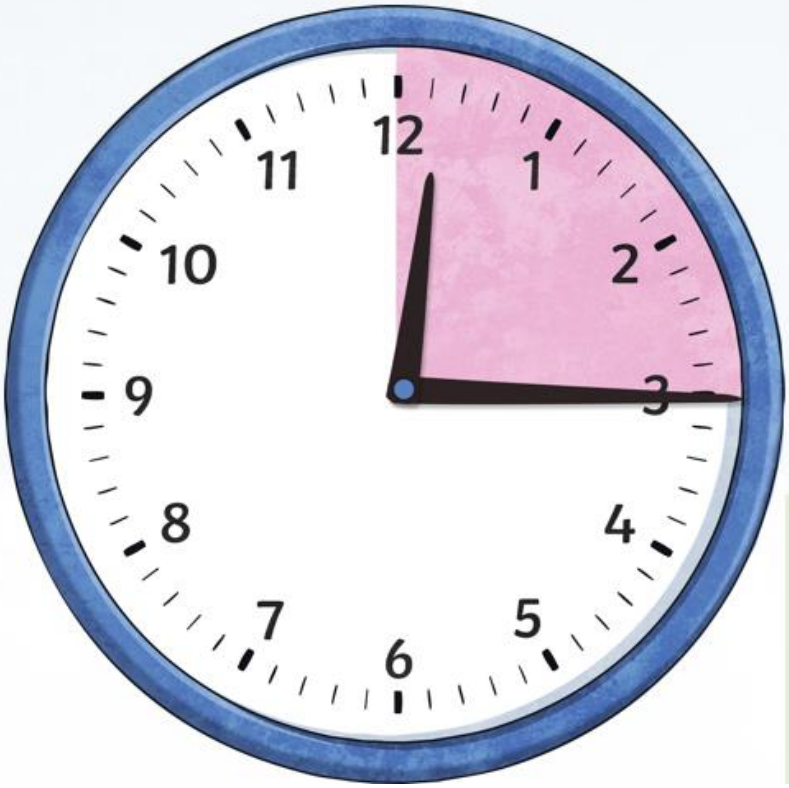

quarter past

The time shows
quarter past 12

When the big hand points to 9, it means...

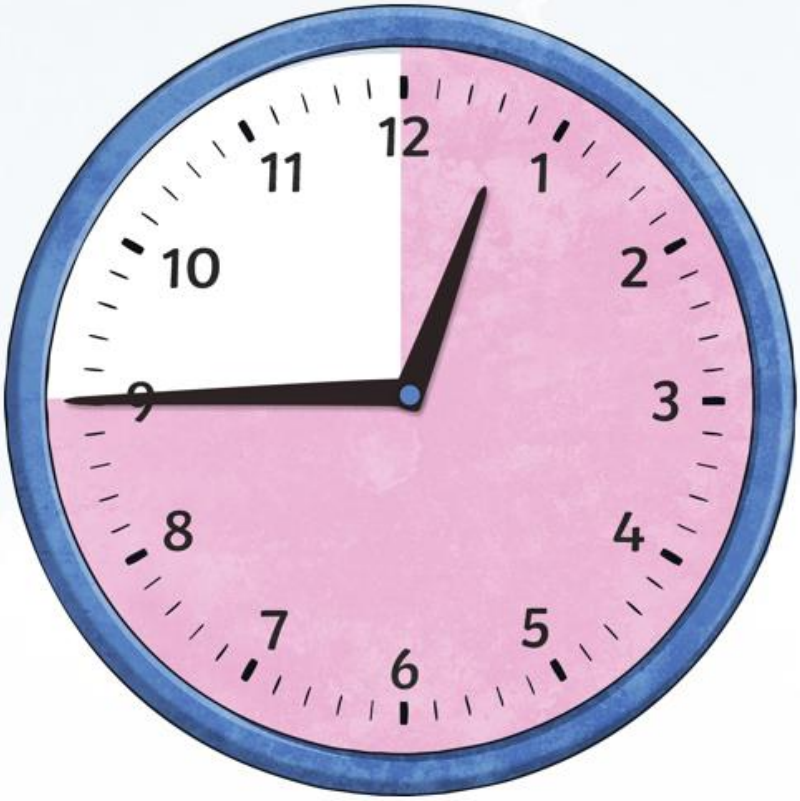

quarter to

The time shows
quarter to 1

Telling the Time

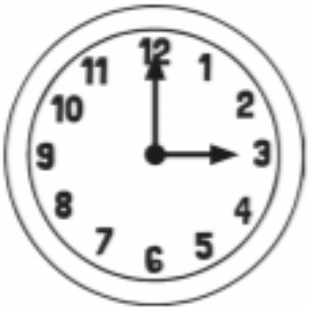

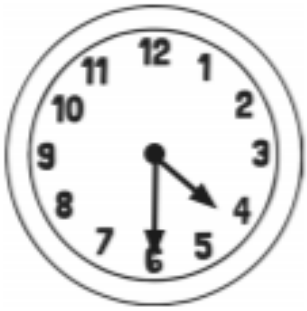

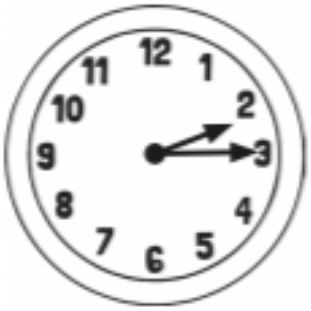

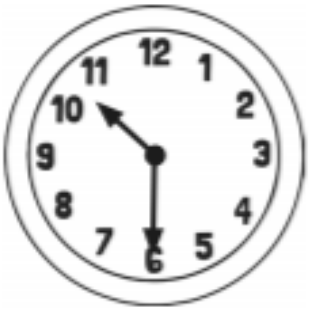

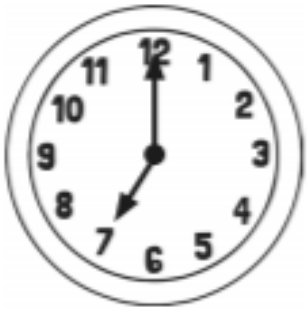

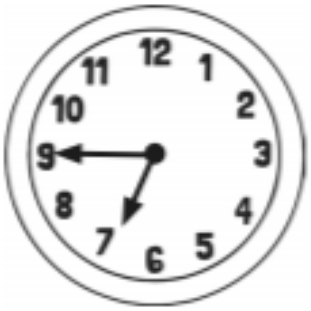

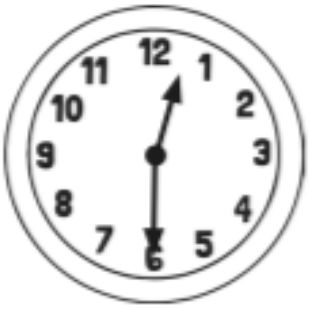

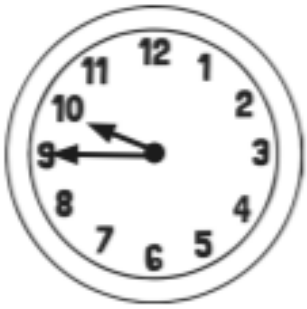

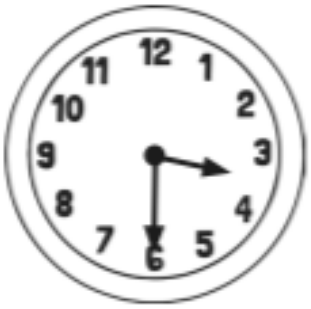

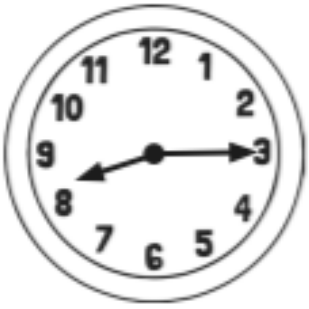

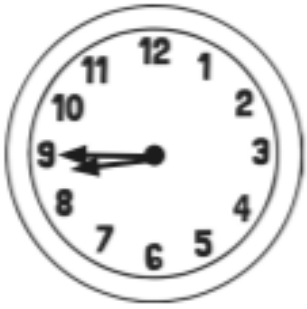

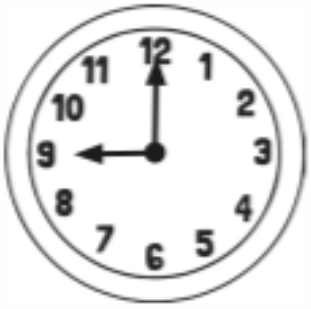

Write down the time each clock is showing on the line underneath.

Telling the Time **Answers**

Write down the time each clock is showing on the line underneath.

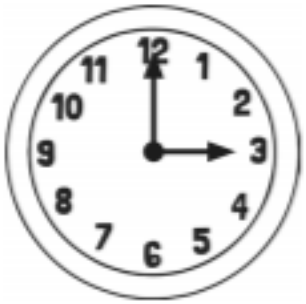 3 o'clock	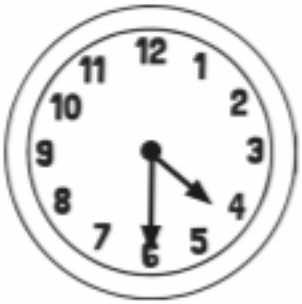 half past 4	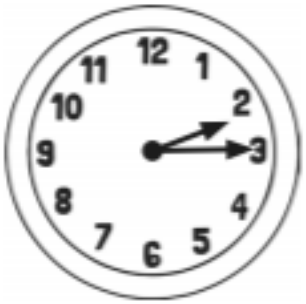 quarter past 2
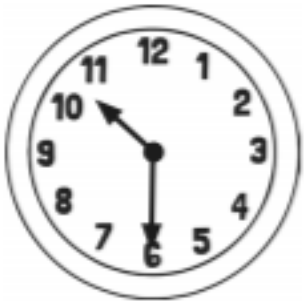 half past 10	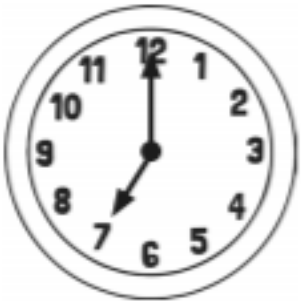 7 o'clock	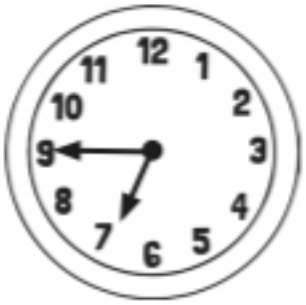 quarter to 7
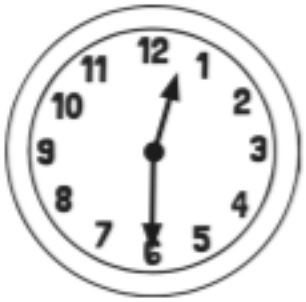 half past 12	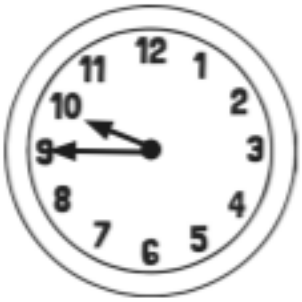 quarter to 10	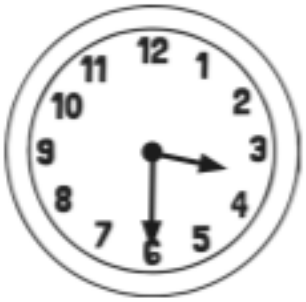 half past 3
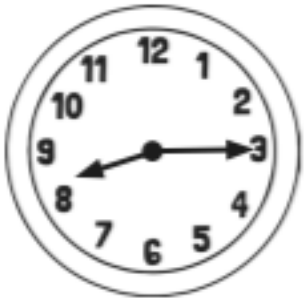 quarter past 8	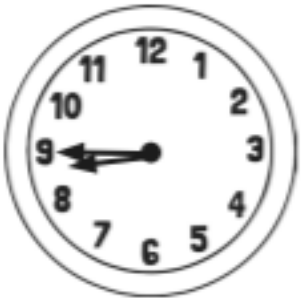 quarter to 9	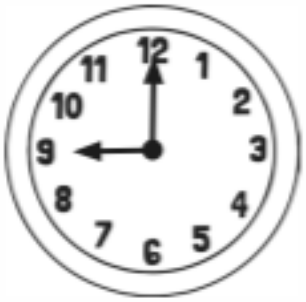 9 o'clock