Locating Mountains

I can locate key mountain ranges of the world.

Use a map/atlas to label the following mountain ranges in Europe:

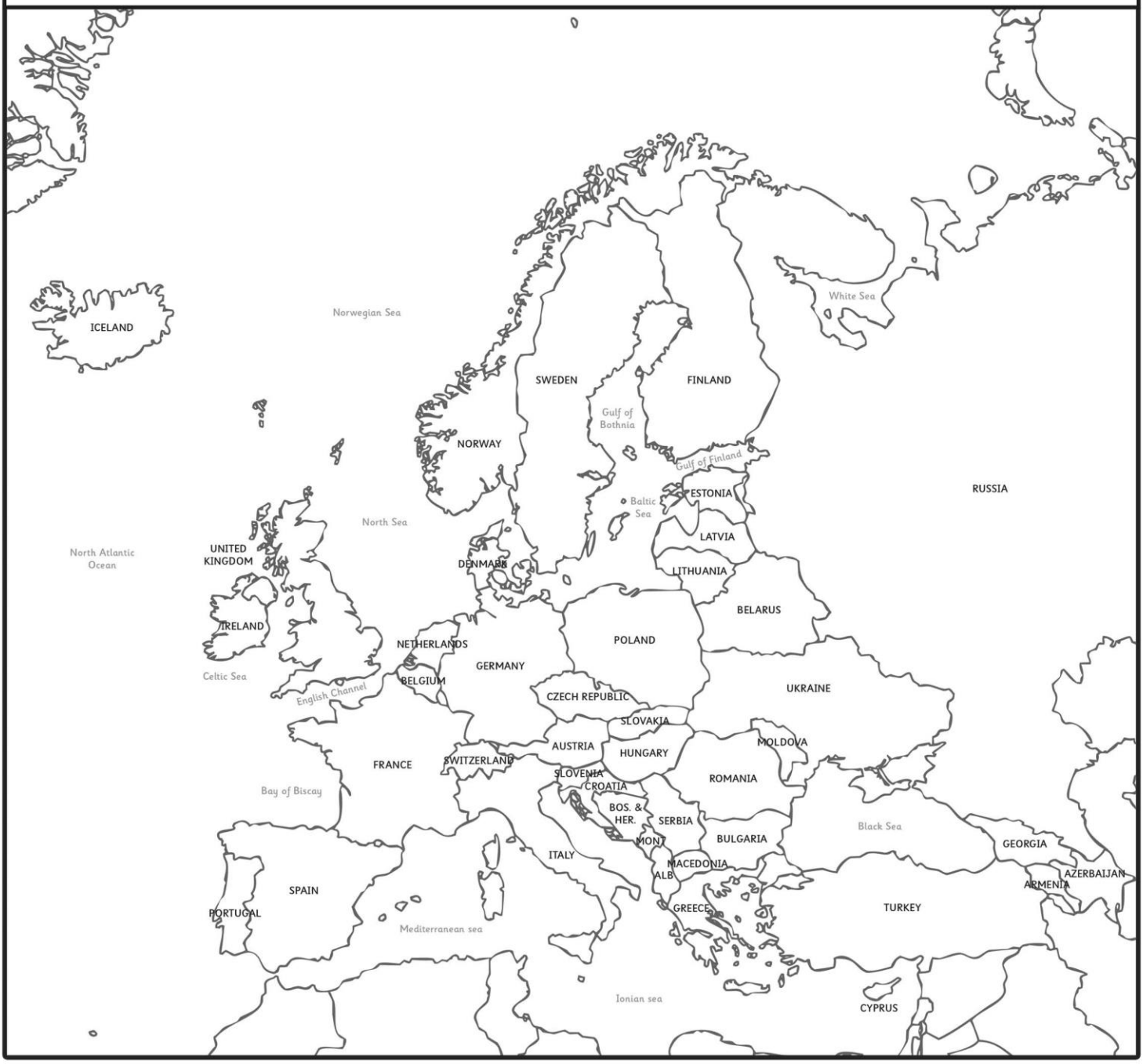

Pyrenees, Alps, Carpathians, Apennines, Urals, Balkan Mountains.

Locating Mountains

I can locate key mountain ranges of the world.

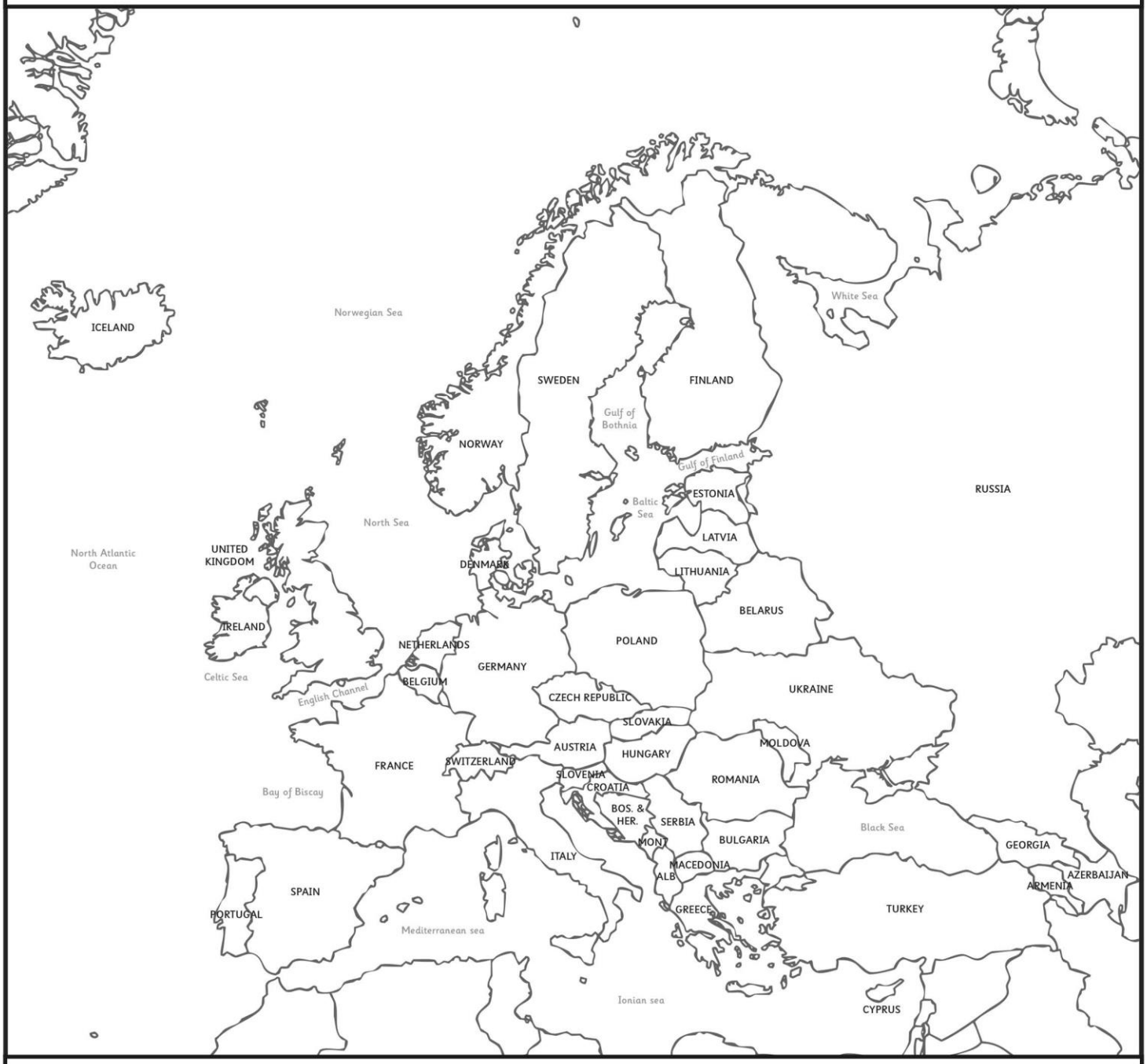

Use a map/atlas to label the following mountain ranges in Europe:
Pyrenees, Alps, Carpathians, Apennines, Urals, Balkan Mountains.

Extension Task:
Research where the highest peaks within Europe are located and label them on your map.

Locating Mountains

I can locate key mountain ranges of the world.

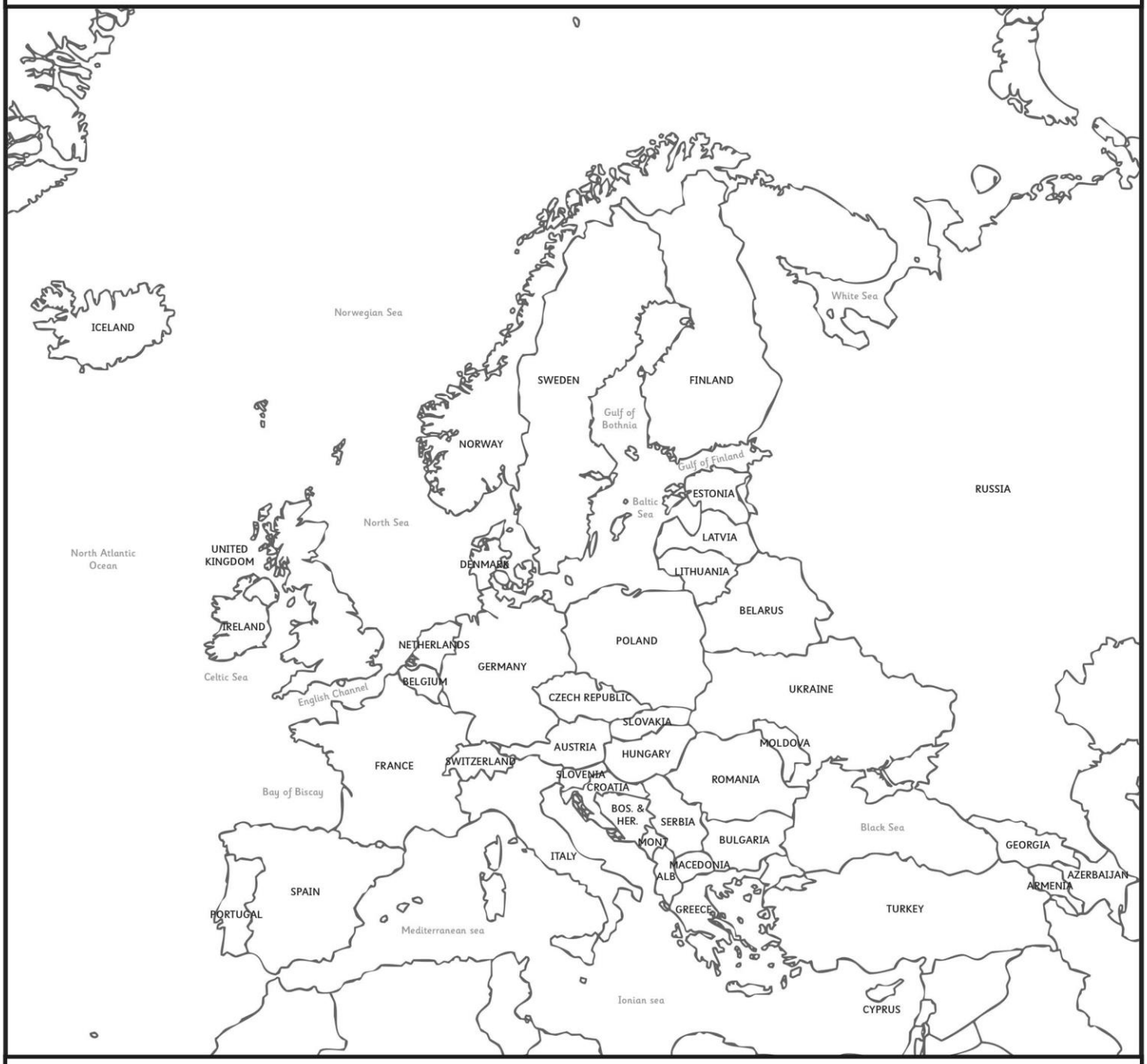

Use a map/atlas to label the following mountain ranges in Europe:
Pyrenees, Alps, Carpathians, Apennines, Urals, Balkan Mountains.

Extension Task:
Research where the highest peaks within Europe are located and label them on your map.

1. What colour are the mountains on your map?

_____

2. How are the highest individual mountains shown on your map?

_____

3. Write a list of the highest five mountains from highest to lowest.

4. Fill in the table below using a map to get the information.

Mountain Area	Continent	Mountain Name	Height
Andes Mountain		Anconcagua	
	North America		4399
		Mt. Everest	
Pyrenees		Pic De Aneto	
Alps			4807
Great Dividing Range	Australasia		2209
		Mt. Elbrus	
Ethiopian Highlands			4307